Cambridge Assessment International Education

Cambridge International AS & A Level

GEOGRAPHY **9696/41**

Paper 4 Advanced Human Geography Options **May/June 2022**

INSERT **1 hour 30 minutes**

INFORMATION

- This insert contains all the resources referred to in the questions.
- You may annotate this insert and use the blank spaces for planning. **Do not write your answers** on the insert.

5930539137-I

This document has **8** pages. Any blank pages are indicated.

© UCLES 2022

Fig. 1.1 for Question 1

Percentage change in farm numbers and farm area by agricultural activity, in New Zealand, an HIC in Australasia, 2002–2016

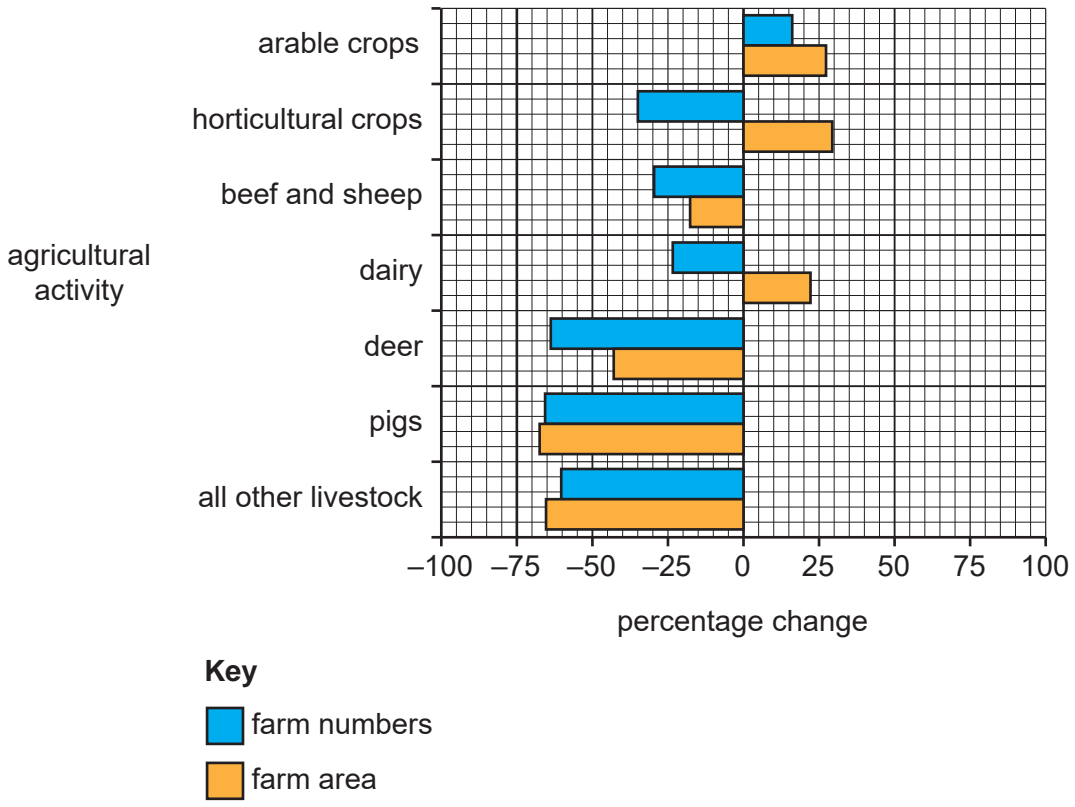

Fig. 4.1 for Question 4

Global population served by off-grid* renewable energy sources, by source type, 2010–2016

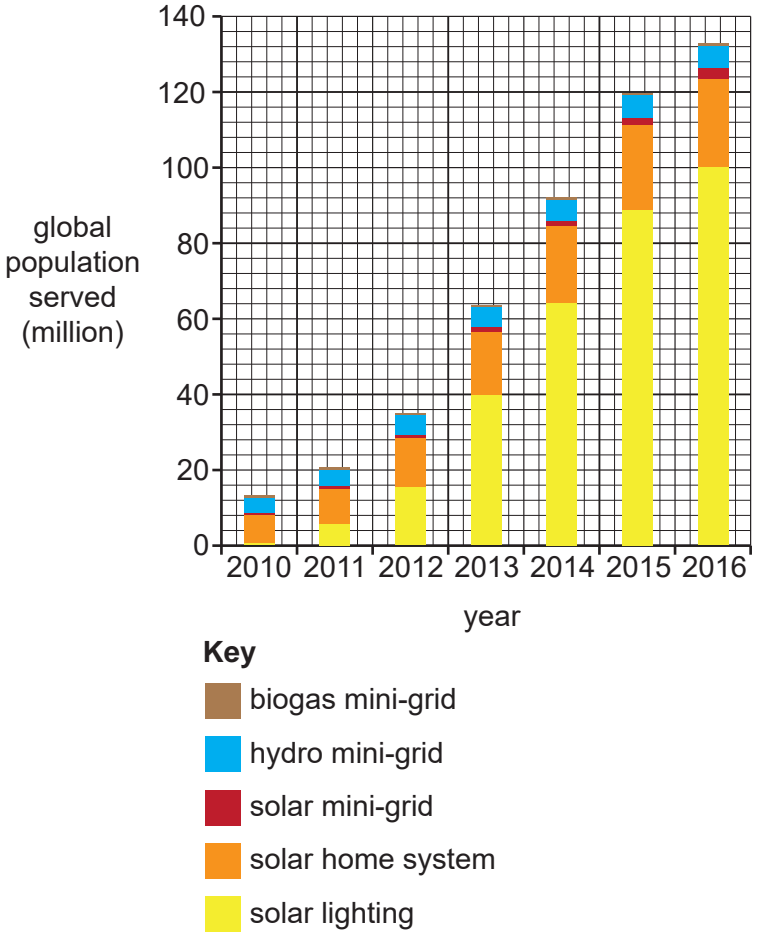

* a supply of electricity (often at a local scale) which is not connected to the national supply system

Table 7.1 for Question 7

Carbon dioxide (CO_2) emissions (kg), by transport type, from international tourism, 2016 and 2030 (estimated)

	CO_2 emissions (kg) per 100 passenger kilometres	
transport type	**2016**	**2030 (estimated)**
car	11.4	7.5
bus	3.0	2.4
rail	2.1	1.9
air	10.4	8.0

© UCLES 2022

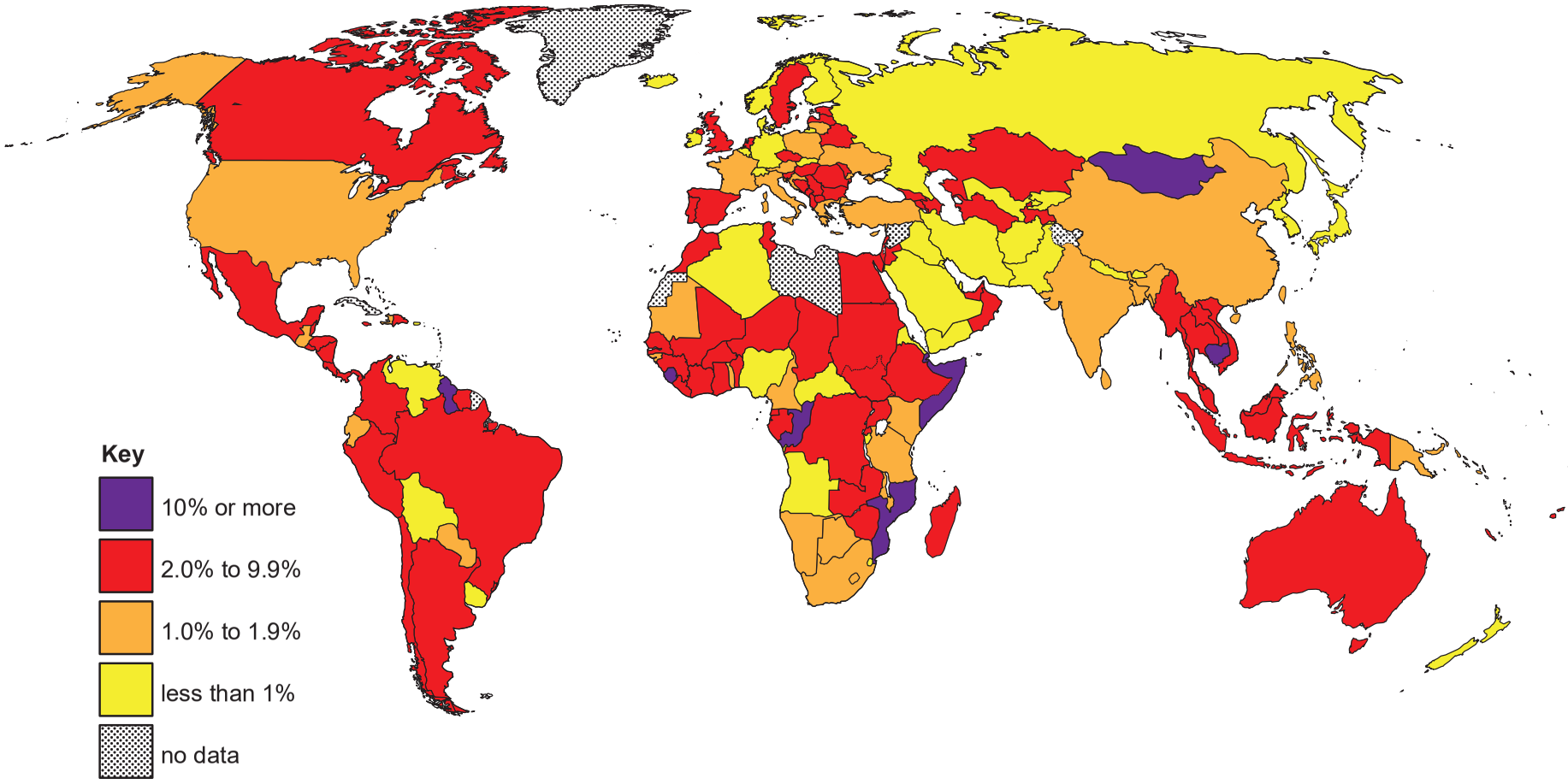

Fig. 10.1 for Question 10

Inflows of foreign direct investment (FDI) as a percentage of gross domestic product (GDP), 2018

© UCLES 2022

PMT

BLANK PAGE

BLANK PAGE

© UCLES 2022

BLANK PAGE

The boundaries and names shown, the designations used and the presentation of material on any maps contained in this question paper/insert do not imply official endorsement or acceptance by Cambridge Assessment International Education concerning the legal status of any country, territory, or area or any of its authorities, or of the delimitation of its frontiers or boundaries.

Permission to reproduce items where third-party owned material protected by copyright is included has been sought and cleared where possible. Every reasonable effort has been made by the publisher (UCLES) to trace copyright holders, but if any items requiring clearance have unwittingly been included, the publisher will be pleased to make amends at the earliest possible opportunity.

To avoid the issue of disclosure of answer-related information to candidates, all copyright acknowledgements are reproduced online in the Cambridge Assessment International Education Copyright Acknowledgements Booklet. This is produced for each series of examinations and is freely available to download at www.cambridgeinternational.org after the live examination series.

Cambridge Assessment International Education is part of Cambridge Assessment. Cambridge Assessment is the brand name of the University of Cambridge Local Examinations Syndicate (UCLES), which is a department of the University of Cambridge.

© UCLES 2022